sekwababe@gmail.com 25 Jul 2016

13. INTERVALS EXERCISES

Exercise 1

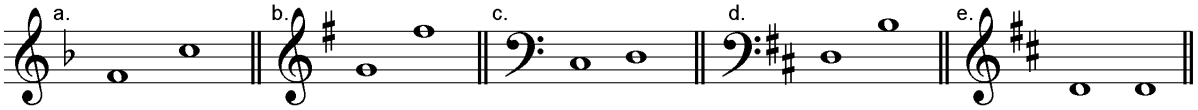

Give the number (e.g. 2nd, 3rd, 4th etc.) of each of these melodic intervals.

Exercise 2

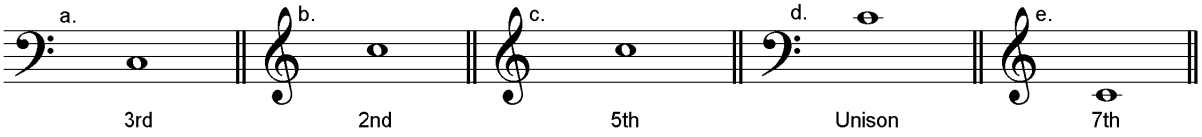

Above each note, write a higher note to make the named **harmonic interval**. The key is C major.

Exercise 3

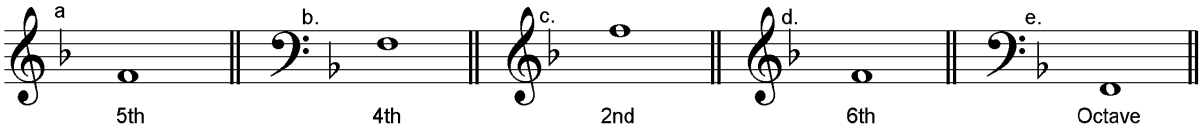

Above each note, write a higher note to make the named **harmonic interval**. The key is F major.

Exercise 4

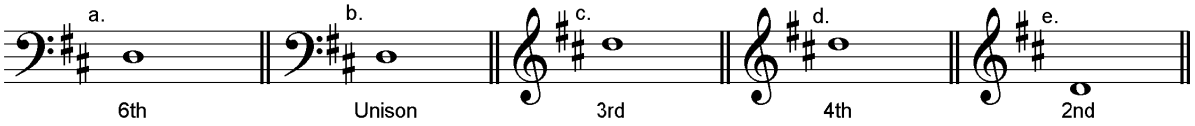

Next to each note, write a higher note to make the named **melodic interval**. The key is D major.

Exercise 5

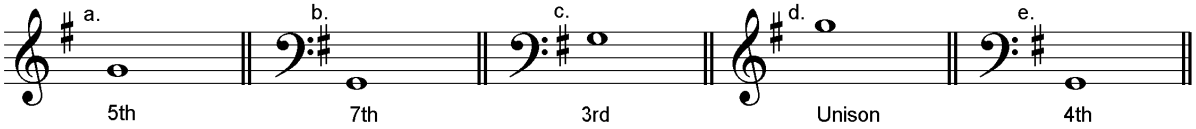

Next to each note, write a higher note to make the named **melodic interval**. The key is G major.

Exercise 6

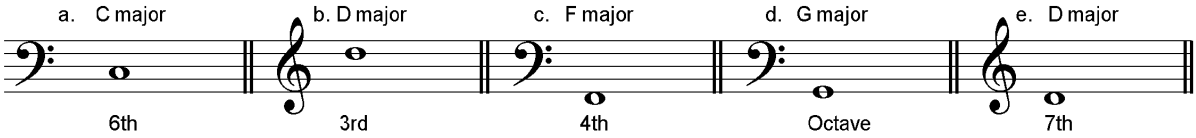

Next to each note, write another note to make the named **melodic interval**. Include any necessary accidentals. The key is given in each case.

sekwababe@gmail.com 25 Jul 2016

13. INTERVALS ANSWERS

Exercise 1

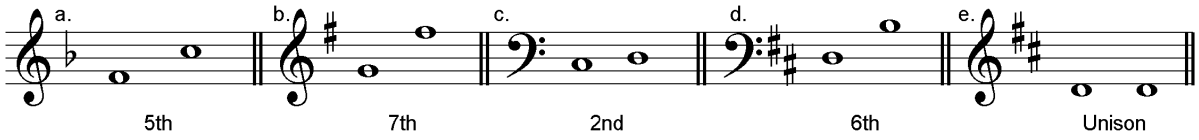

Exercise 2

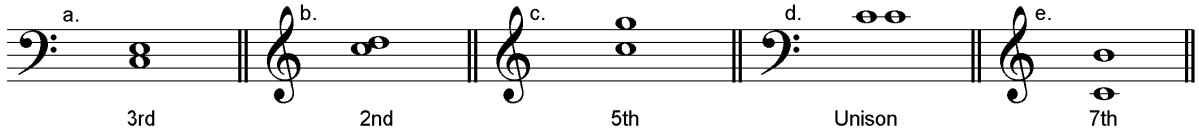

Exercise 3

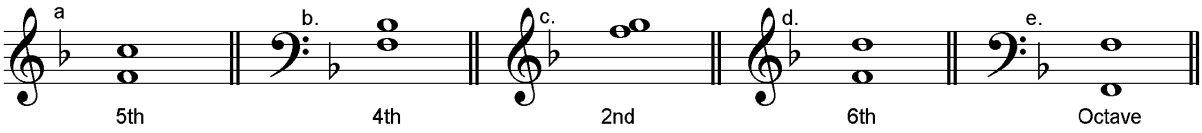

Exercise 4

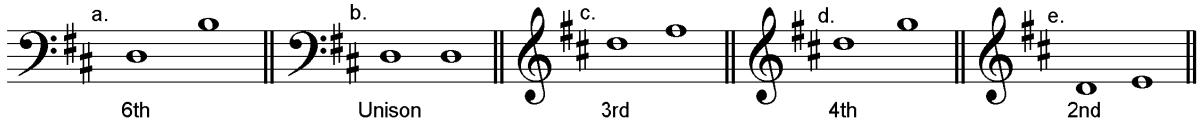

Exercise 5

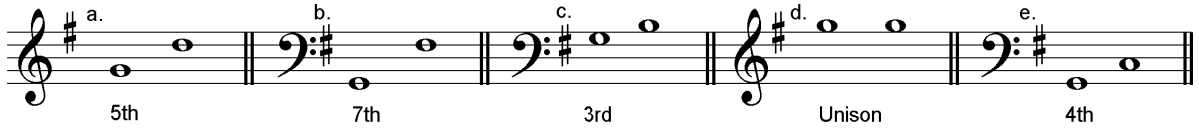

Exercise 6

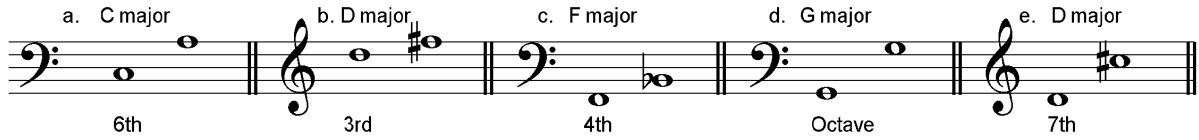